विद्या सवर्धि साधिका

ANANDALAYA

Weekly Test 3

Class : II

Subject : MATHEMATICS | M.M : 20
Date : 16/02/2016 | Time : 1 Hour

Name : _____ Section: ____ Roll No. : _____

1. Fill in the boxes: 3

a) 3 + 3 + 3 + 3 + 3 = ☐ x ☐

b) 7 times 6 = ☐

c) 9 x ☐ = 27

d) 7 x 4 = ☐ x 7

e) 24 = ☐ x ☐

f) ☐ comes just before Thursday.

2. Find the product of : 2½

a)
```
  4 0
x  3
-----
```

b)
```
  7 5
x 4
---
```

3. Ria has 12 pizzas. Each pizza was cut into 5 pieces. How many pieces are there in all? 2

4. Observe the patterns given below carefully and complete them : 2

a) 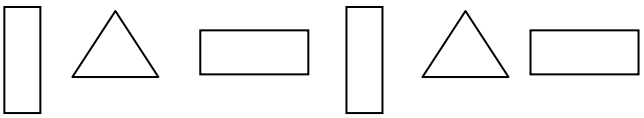 ____ _____

b) 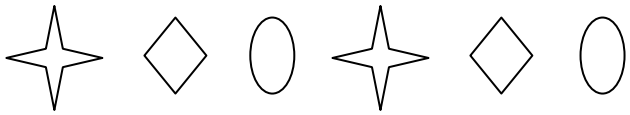 _____ _____

5. Fill in the empty boxes with appropriate answers : 3

Name of the shape	Number of faces	Number of edges	Number of corners
a. Cuboid	_____	12	8
b. _____	1	0	0
c. Cylinder	3	_____	0
d. _____	2	1	1

6. Look at the hands of the clocks and write the time in 2 different ways : 2

a)

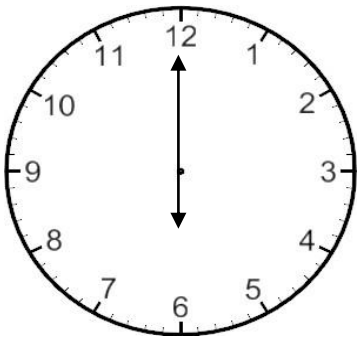

b)

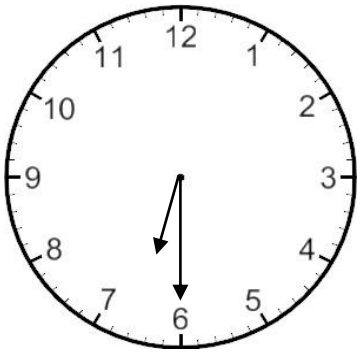

7. Draw the hands of a clock according to the given time : 2

a)

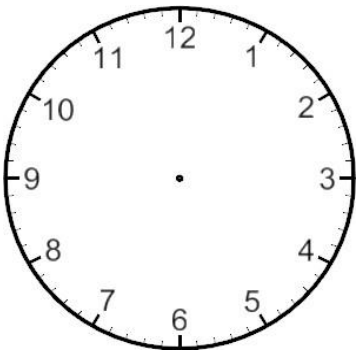

<u>12 : 00</u>

b)

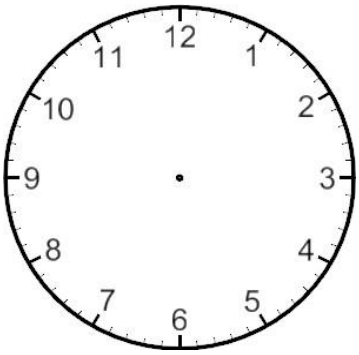

<u>Half past 3</u>

8. Sia has drawn the calendar of 2016. She has forgotten to write some of the months and the number of days in the months. Help her by completing the calendar. 3½

CALENDAR – 2016			
	February	March	April
31		31	30
May	June	July	August
31	30	31	
September		November	December
	31	30	31